Identical Circuits

Instructions

Which of the 12 circuits below would be identical to circuits A, B and C if built? There may be several identical circuits in each case.

Circuit diagram	**A.** 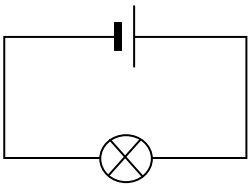	**B.** 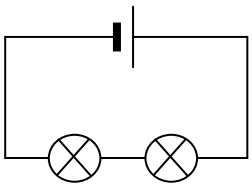	**C.** 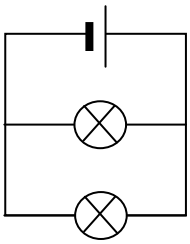
Identical Circuits			

1. 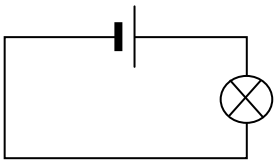	**2.** 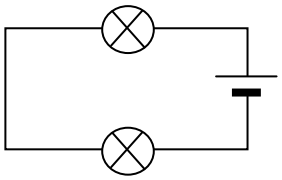	**3.** 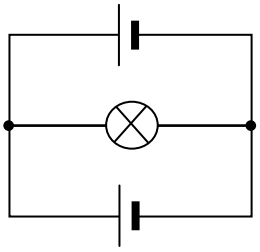	**4.** 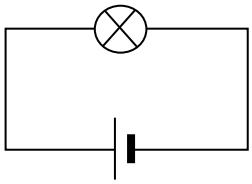
5. 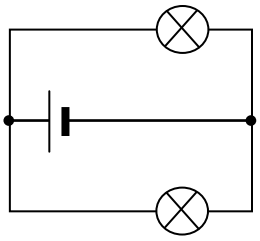	**6.** 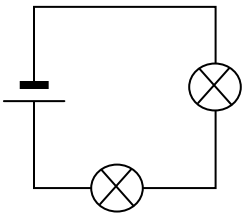	**7.** 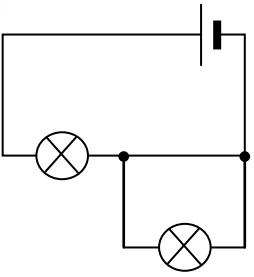	**8.** 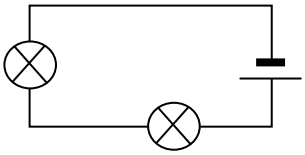
9. 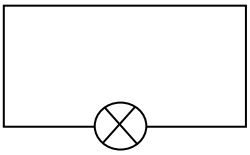	**10.** 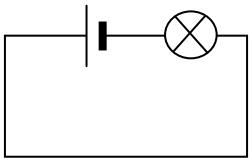	**11.** 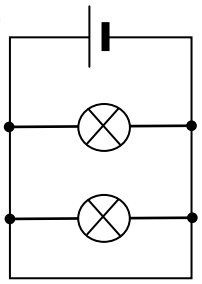	**12.** 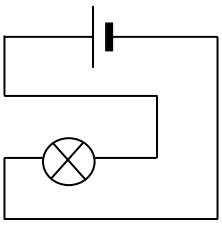

Further task

In which circuits would no lamps light?

© ORB Education Visit http://www.orbedu.com for the full, editable versions with solutions.